Acute, Obtuse and Right Angles

Look at these different angles:

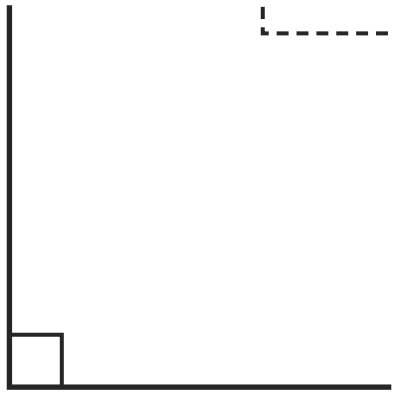

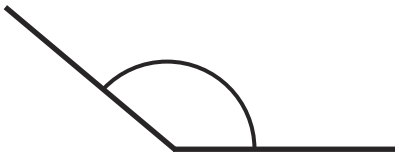

Right Angle

a square 90°.

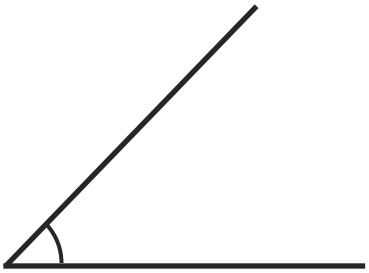

Obtuse Angle

is greater than a right angle.

Acute Angle

is smaller than a right angle.

Write the type of angle:

1

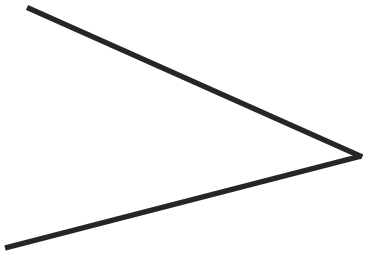

2

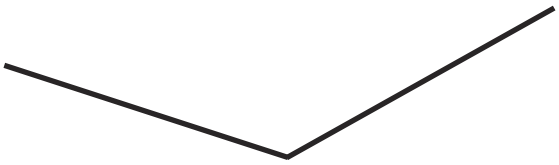

3

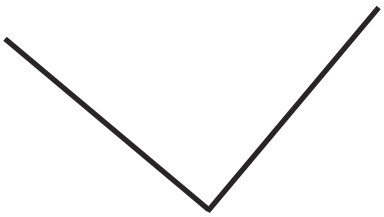

4

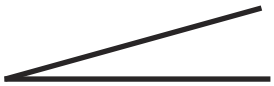

5

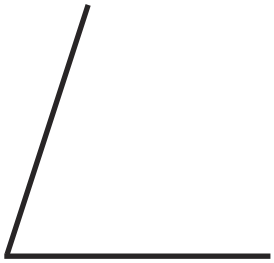

6

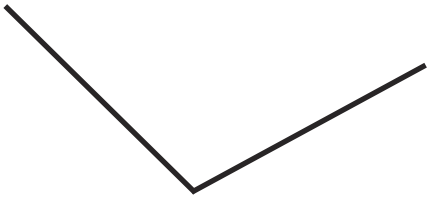

7

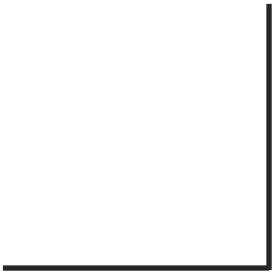

8

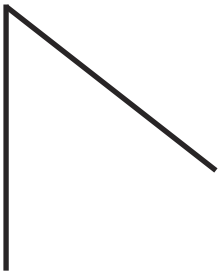